Compare numbers

1 **a)** Tick the greatest number.

10	fifteen
nine	twenty ✓

b) Tick the smallest number.

1 ten and 6 ones	twelve ✓
10 + 8	13

2 Write the missing phrase.

less than | greater than | equal to

a) 12 is less than 15

b) 15 is greater than 13

c) 20 is equal to twenty

d) 1 ten and 3 ones is less than 14

3 Write < or > in each circle.

a) 9 (<) 11

b) 12 (>) 5

c) 15 (>) 13

4 Complete the statements.

a) 17 is greater than [16]

b) 13 > [12]

c) 16 < [17]

d) [19] = 1 ten and 9 ones

e) 10 + 4 > [13]

f) [15] < one more than 15

Various answers for all except d).

Did you get the same answers as your partner?

© White Rose Maths 2019